NAME _____ DATE _____

IDENTIFICATION OF THE NUMBERS

Find Less than and greater than numbers and arrange the numbers sequence.

a)

345 453 543

What is the greatest number? _____.

What is the smallest number? _____.

Order the numbers from smallest to greatest: _____, _____, _____.

b)

678 786 876

What is the greatest number? _____.

What is the smallest number? _____.

Order the numbers from smallest to greatest: _____, _____, _____.

edubuzzkids.com © 2013. All Rights Reserved.